Worksheet 17. **Material: Chapter 5.**

name _____

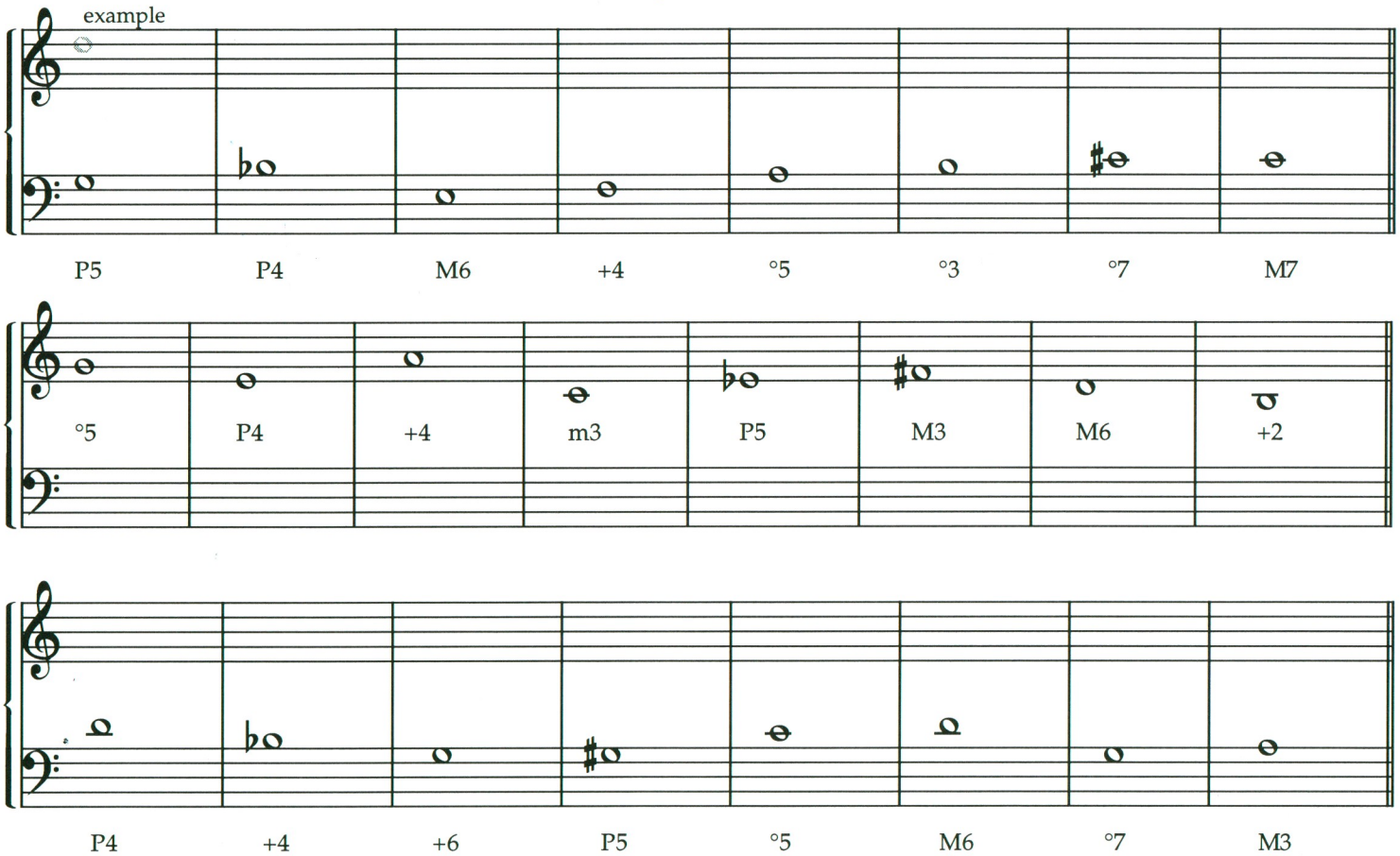

Write in the other staff a compound version of the requested interval from the given note (compound = plus one or more octaves).